REACHING HIGH

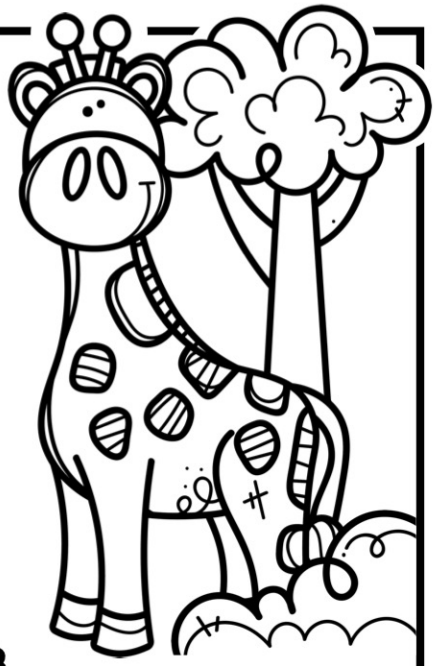

NAME: _____

DIRECTIONS:

Draw a circle around the **HIGHEST** pitched note on each staff.

1. 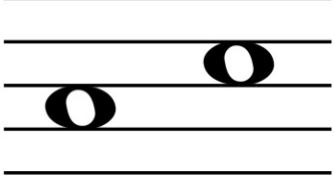

2. 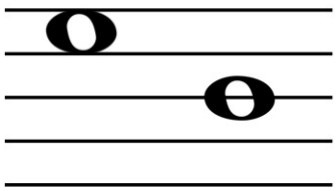

3. 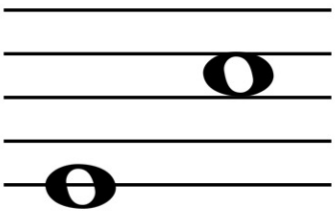

4. 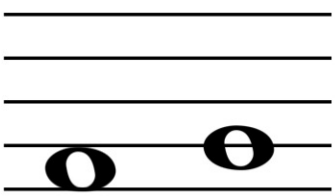

5. 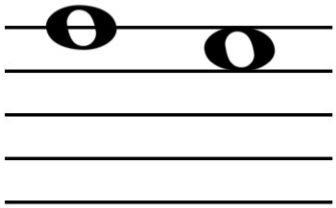

6. 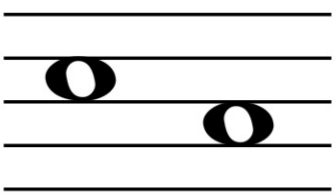

7. 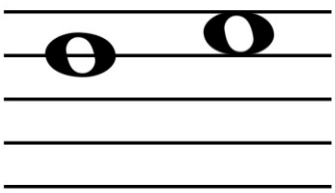

8. 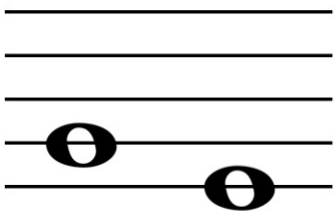

9. 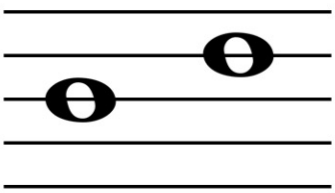

10. 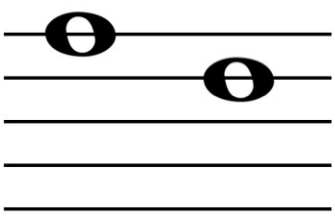

11. 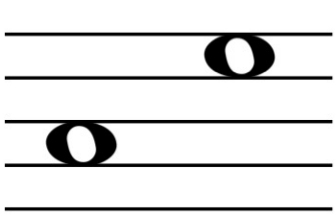

12. 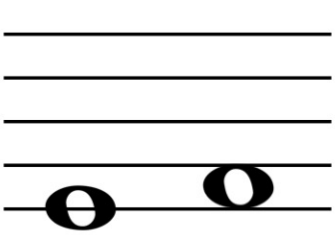

COPYRIGHT 2020 MUSIC WITH SARA BIBEE

REACHING LOW

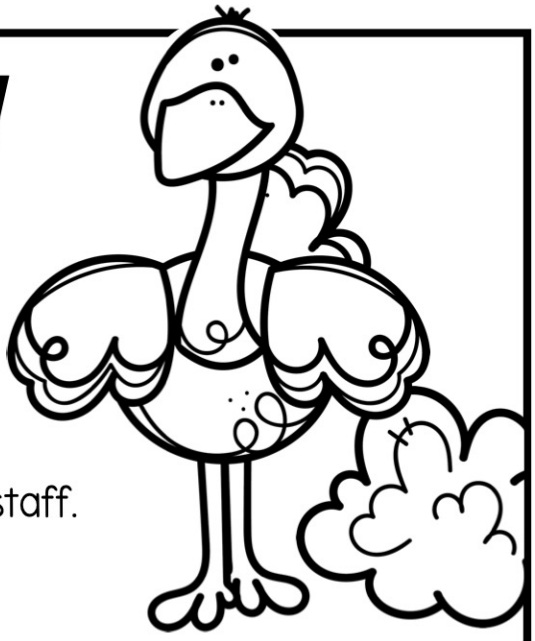

NAME: _____

DIRECTIONS:

Draw a circle around the **LOWEST** pitched note on each staff.

1. 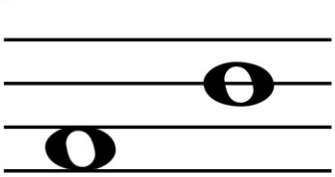

2. 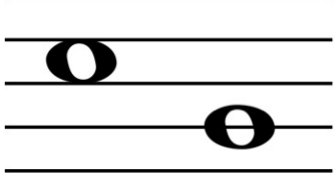

3. 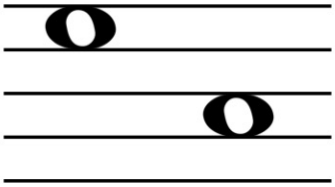

4. 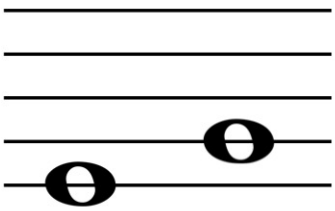

5. 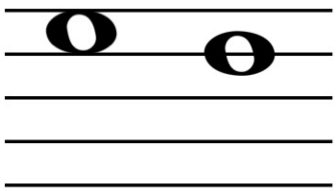

6. 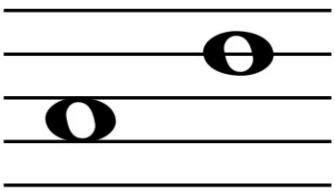

7. 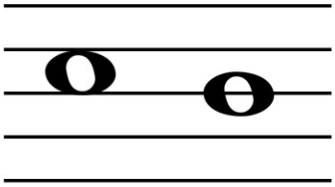

8. 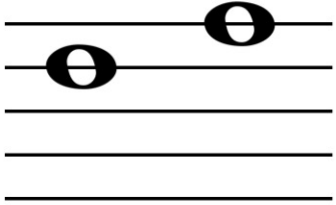

9. 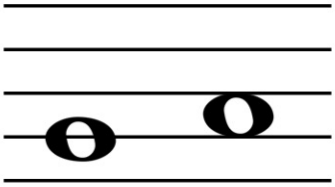

10. 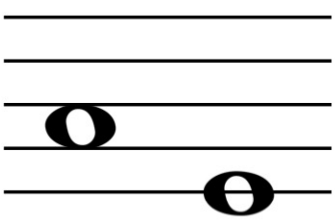

11. 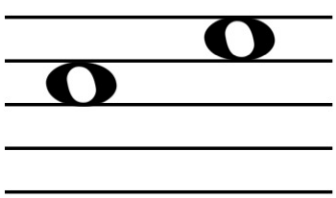

12. 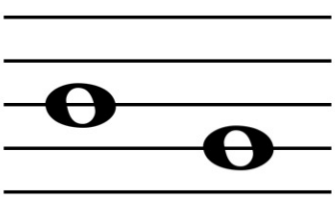

COPYRIGHT 2020 MUSIC WITH SARA BIBEE

HIGH OR LOW?

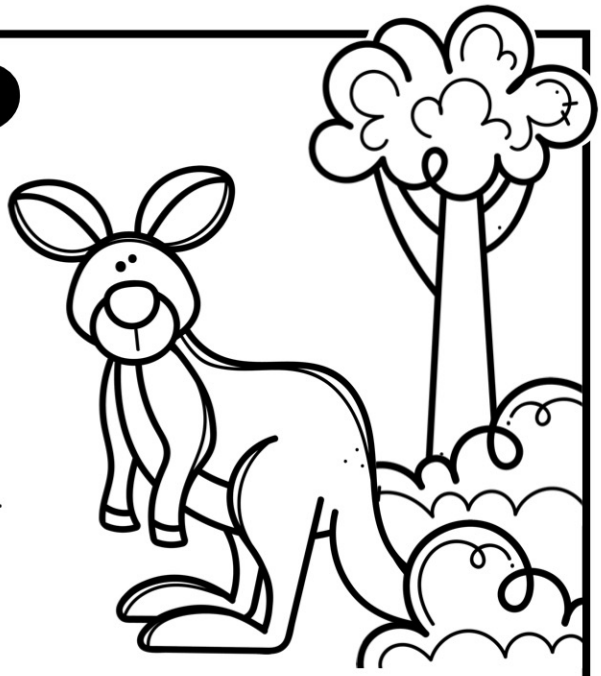

NAME: _____

DIRECTIONS:

Write an **H** under the **HIGHEST** pitched note on each staff.

Write an **L** under the **LOWEST** pitched note on each staff.

1.

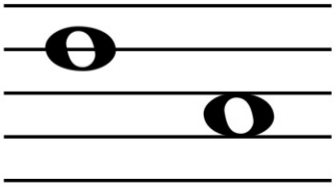

___ ___

2.

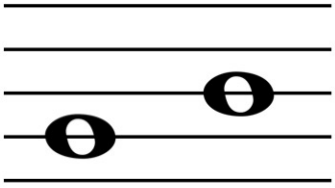

___ ___

3.

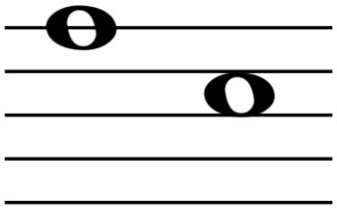

___ ___

4.

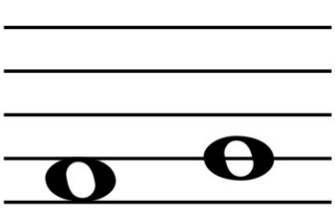

___ ___

5.

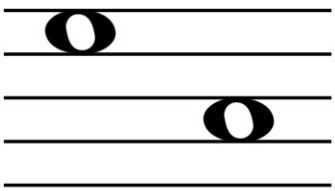

___ ___

6.

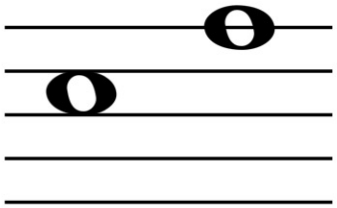

___ ___

7.

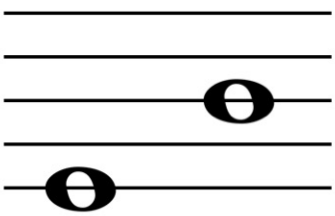

___ ___

8.

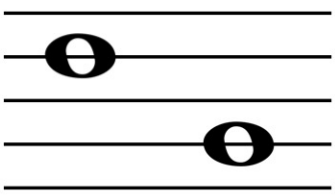

___ ___

9.

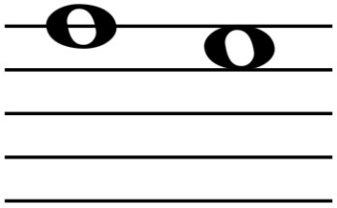

___ ___

COPYRIGHT 2020 MUSIC WITH SARA BIBEE

TRACE 'N DRAW

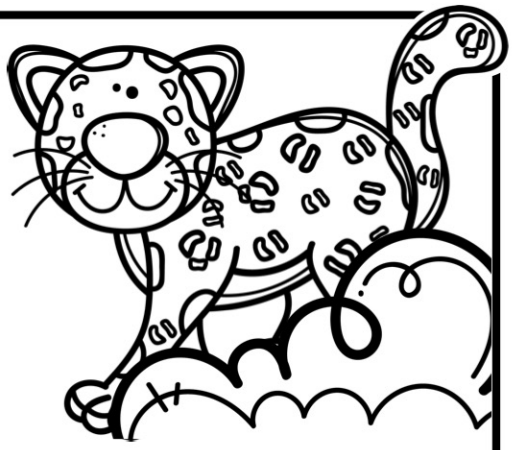

NAME: _____

DIRECTIONS:

For #1-6, **TRACE** along the dotted lines to show a note **HIGHER** in pitch than the note before.

1.

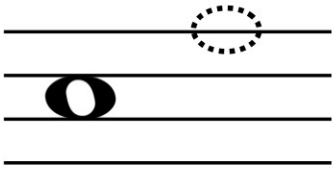

2.

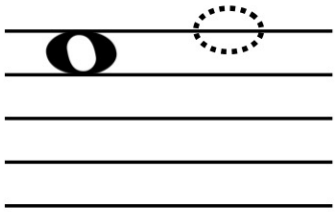

3.

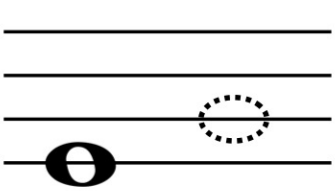

4.

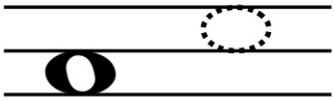

5.

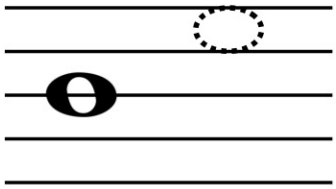

6.

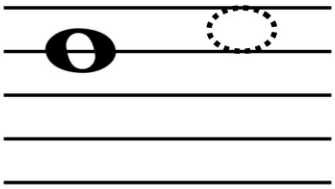

DIRECTIONS:

For #7-12, **DRAW** a note in each box on any line or space that's **HIGHER** in pitch than the note before. Try not to duplicate any answers from the first section.

7.

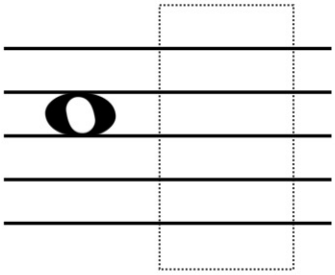

8.

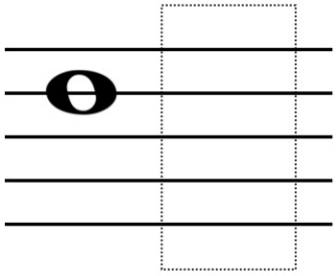

9.

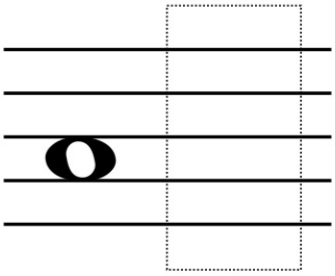

10.

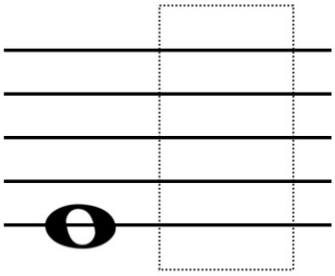

11.

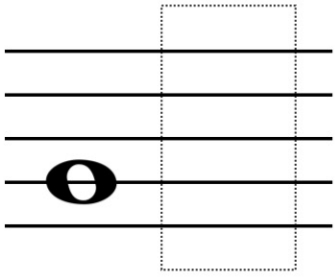

12.

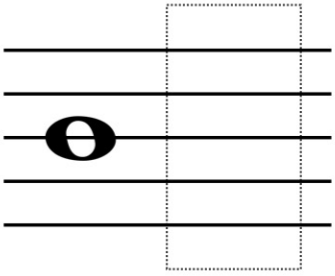

COPYRIGHT 2020 MUSIC WITH SARA BIBEE

TRACE 'N DRAW

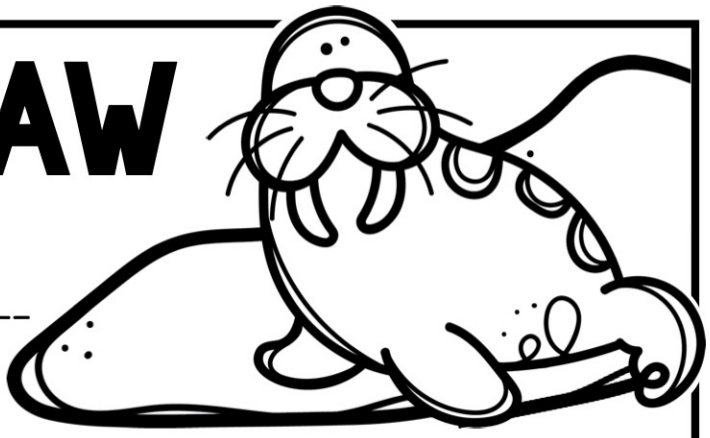

NAME: _____

DIRECTIONS:

For #1-6, **TRACE** along the dotted lines to show a note **LOWER** in pitch than the note before.

1.

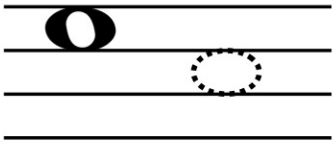

2.

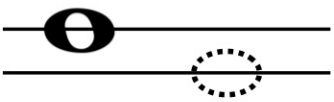

3.

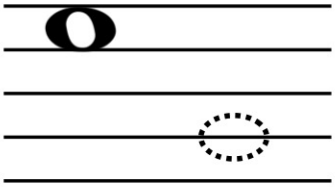

4.

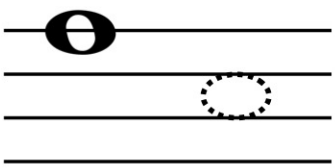

5.

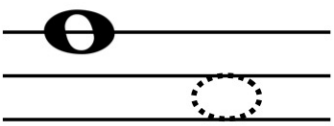

6.

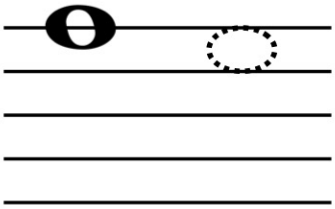

DIRECTIONS:

For #7-12, **DRAW** a note in each box on any line or space that's **LOWER** in pitch than the note before. Try not to duplicate any answers from the first section.

7.

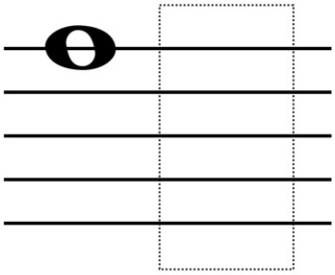

8.

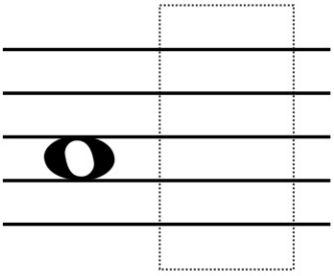

9.

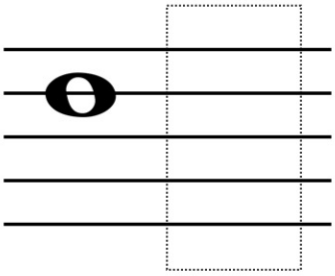

10.

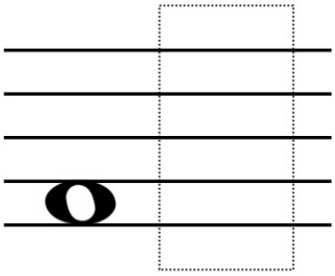

11.

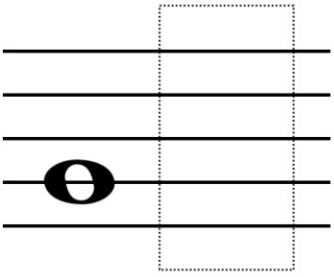

12.

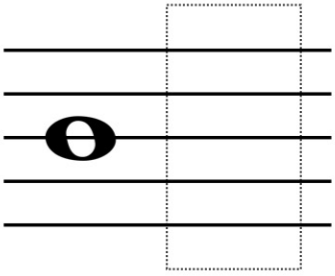

COPYRIGHT 2020 MUSIC WITH SARA BIBEE

UP AND DOWN

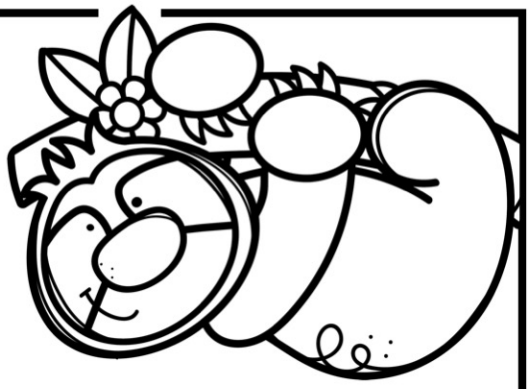

NAME: _____

DIRECTIONS:

Draw an arrow in each box to show whether the pitch is moving higher or lower.

An **UPWARD** arrow ↑ shows the pitch moving **HIGHER**.

A **DOWNWARD** arrow ↓ shows the pitch moving **LOWER**.

1.
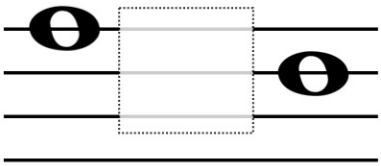

2.
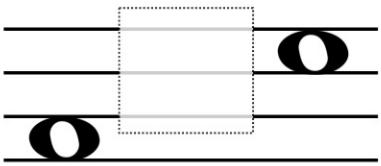

3.
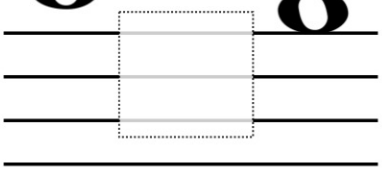

4.
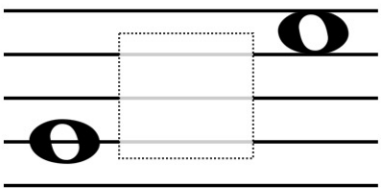

5.
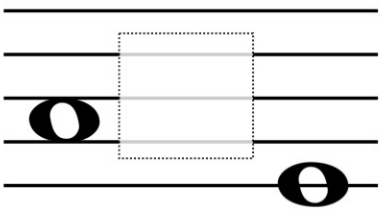

6.
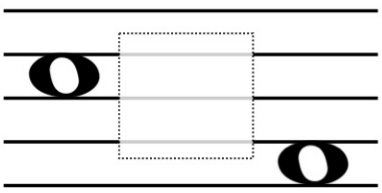

7.
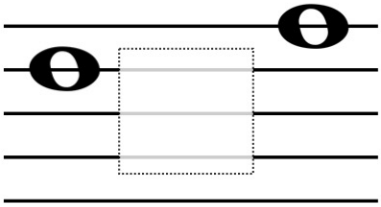

8.
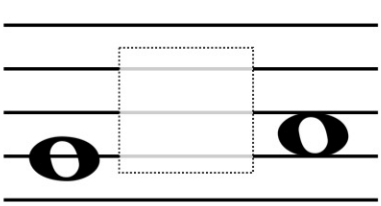

9.
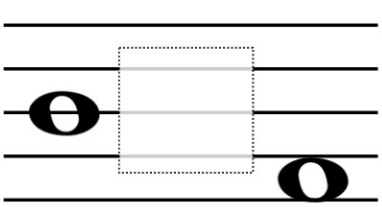

10.
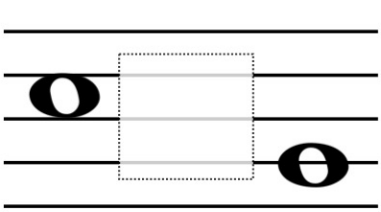

11.
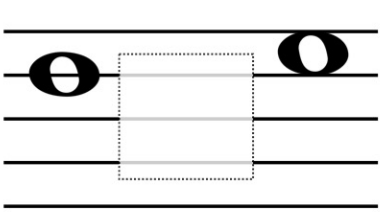

12.
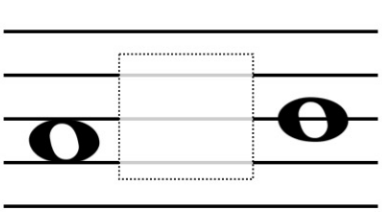

COPYRIGHT 2020 MUSIC WITH SARA BIBEE

REACHING HIGH

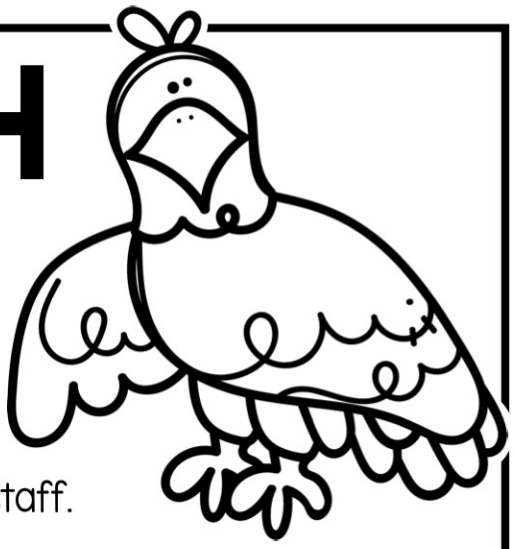

NAME: _____

DIRECTIONS:

Draw a circle around the **HIGHEST** pitched note on each staff.

1. 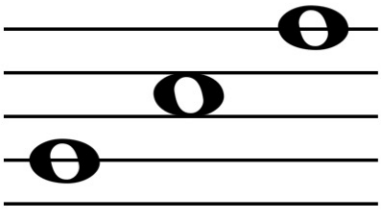

2. 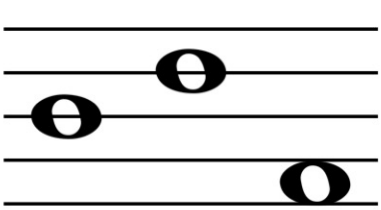

3. 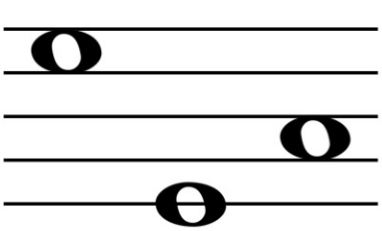

4. 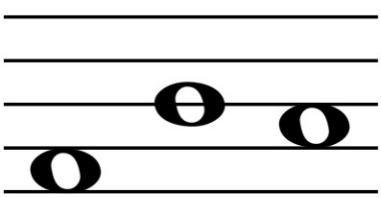

5. 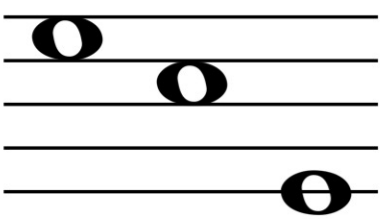

6. 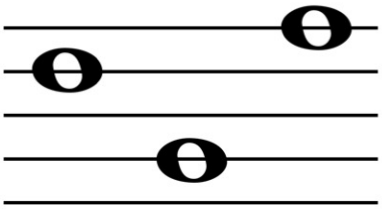

7. 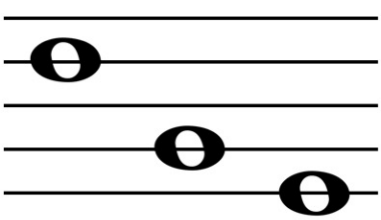

8. 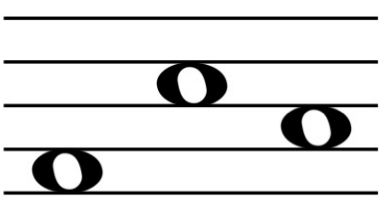

9. 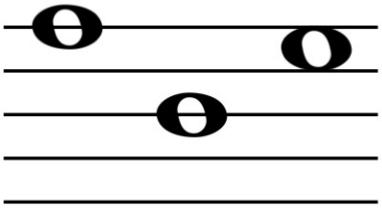

10. 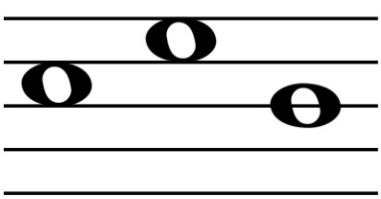

11. 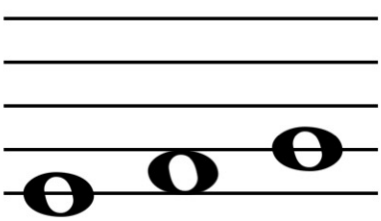

12. 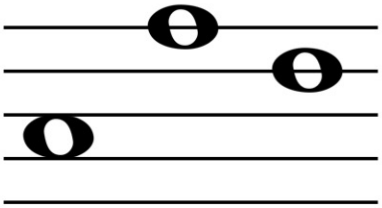

COPYRIGHT 2020 MUSIC WITH SARA BIBEE

REACHING LOW

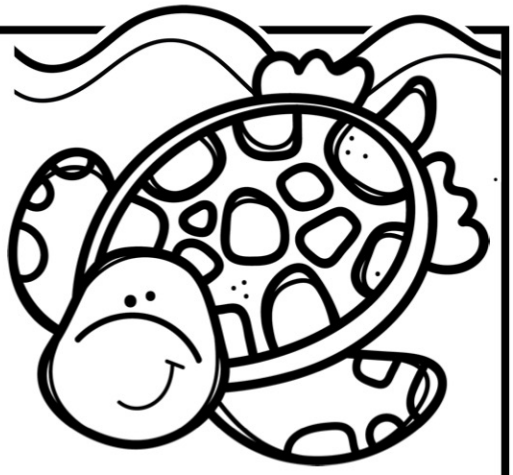

NAME: _____

DIRECTIONS:

Draw a circle around the **LOWEST** pitched note on each staff.

1. 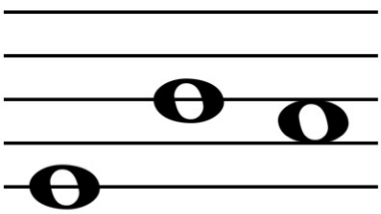

2. 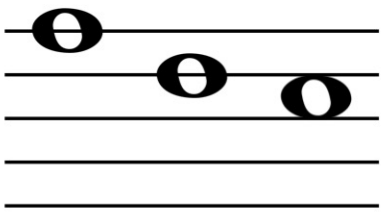

3. 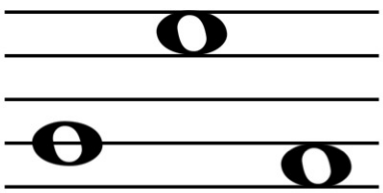

4. 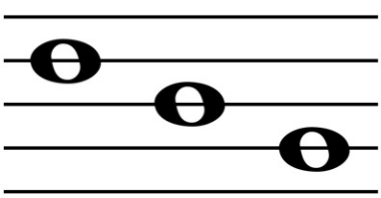

5. 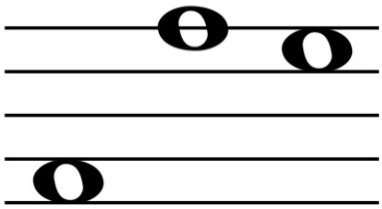

6. 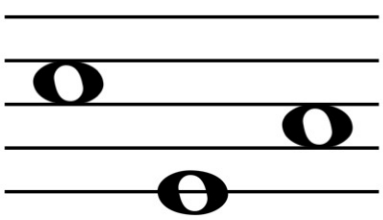

7. 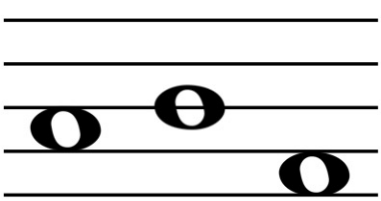

8. 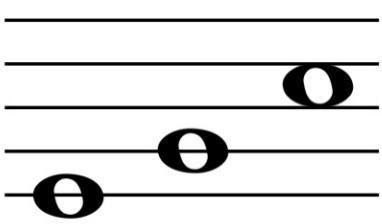

9. 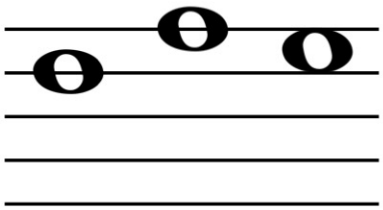

10. 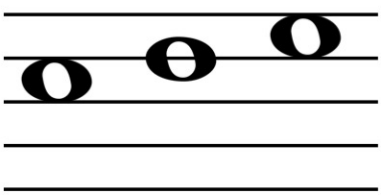

11. 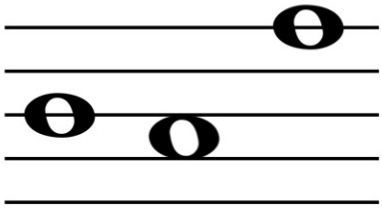

12. 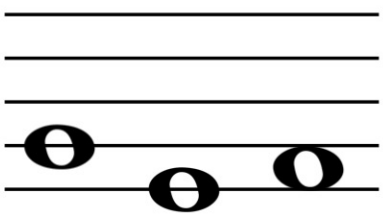

COPYRIGHT 2020 MUSIC WITH SARA BIBEE

IN THE MIDDLE

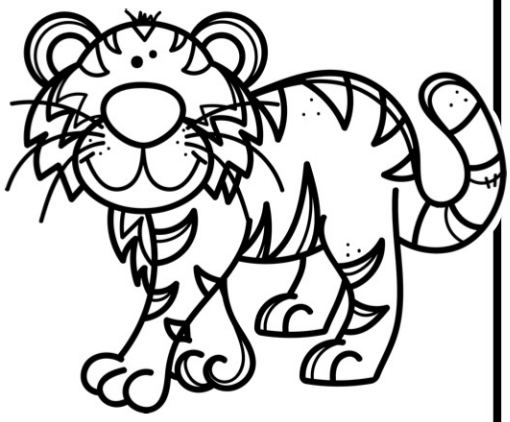

NAME:_____

DIRECTIONS:

Draw a circle around the note that is the **MIDDLE** pitch on each staff.

***This note is pitched between the highest and lowest pitched notes.

1. 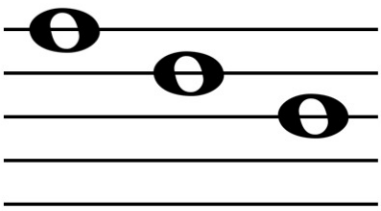

2. 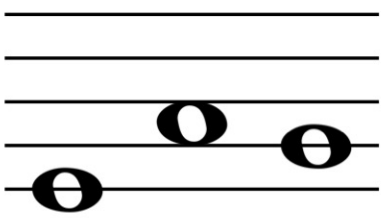

3. 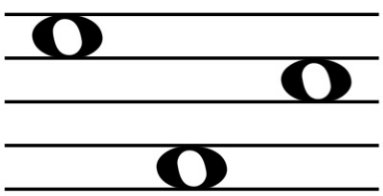

4. 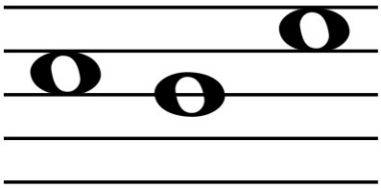

5. 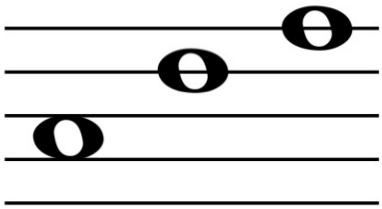

6. 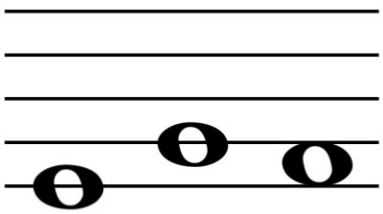

7. 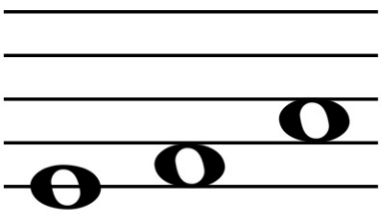

8. 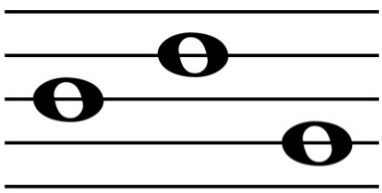

9. 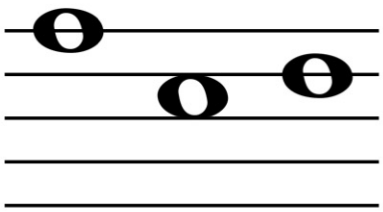

10. 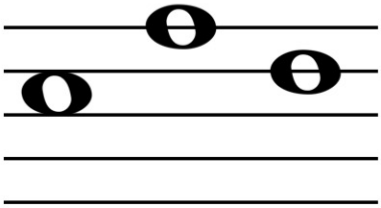

11. 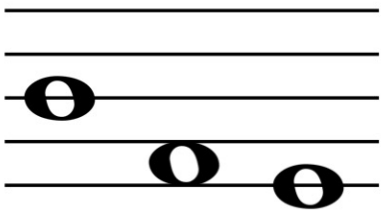

12. 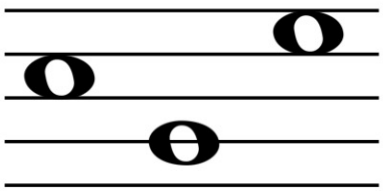

COPYRIGHT 2020 MUSIC WITH SARA BIBEE

HIGH, LOW, OR MIDDLE?

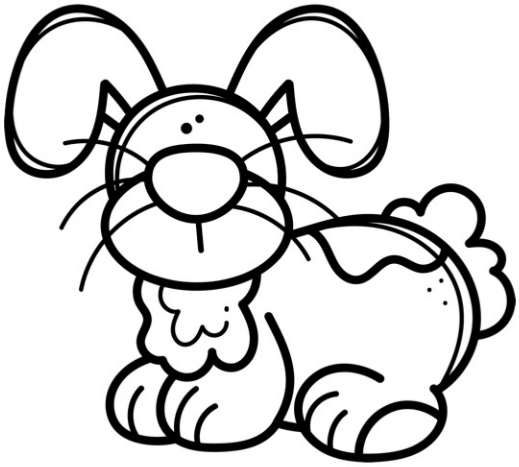

NAME: _____

DIRECTIONS:

Write an **H** under the **HIGHEST** pitched note on each staff.

Write an **L** under the **LOWEST** pitched note on each staff.

Write an **M** under the note that is the **MIDDLE** pitched note on each staff.

1. 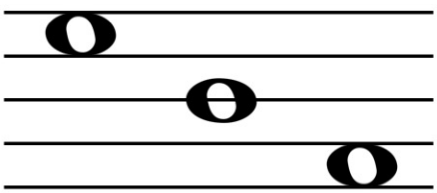

___ ___ ___

2. 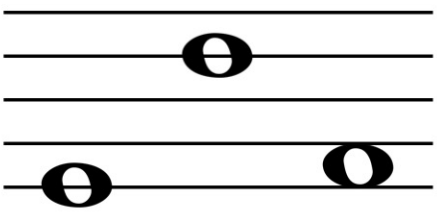

___ ___ ___

3. 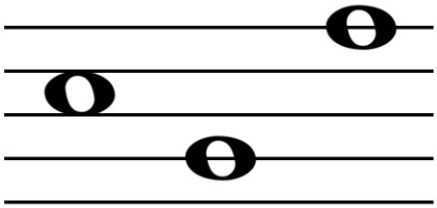

___ ___ ___

4. 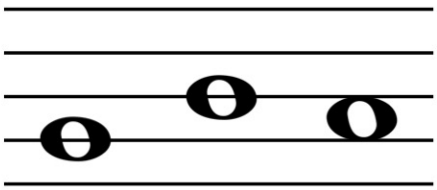

___ ___ ___

5. 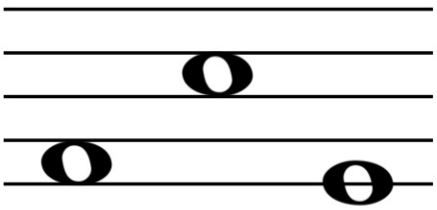

___ ___ ___

6. 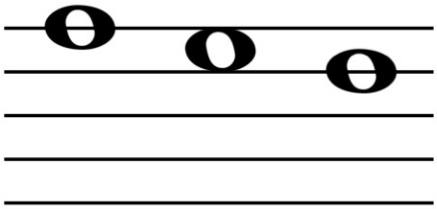

___ ___ ___

7. 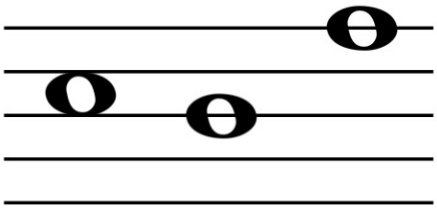

___ ___ ___

8. 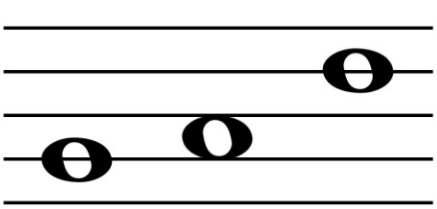

___ ___ ___

9. 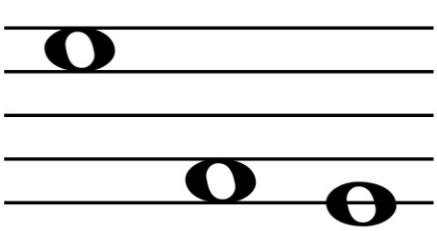

___ ___ ___

COPYRIGHT 2020 MUSIC WITH SARA BIBEE

TRACE 'N DRAW

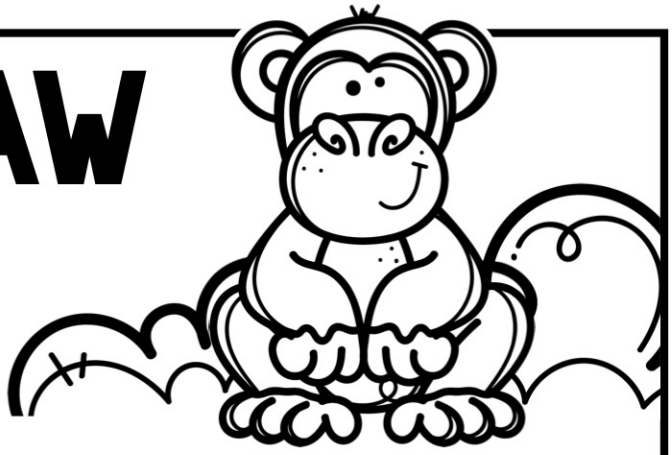

NAME: _____

DIRECTIONS:

For #1-6, **TRACE** along the dotted lines to show a note **HIGHER** in pitch than the other two.

1.
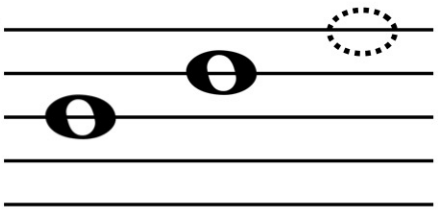

2.
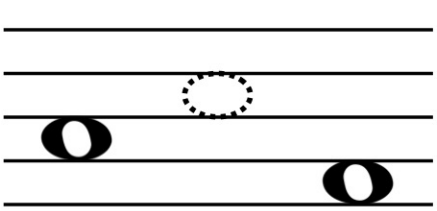

3.
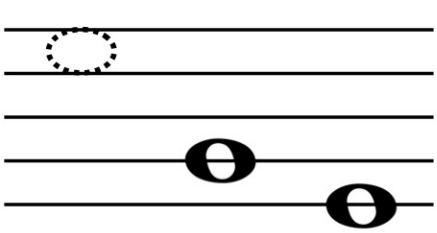

4.
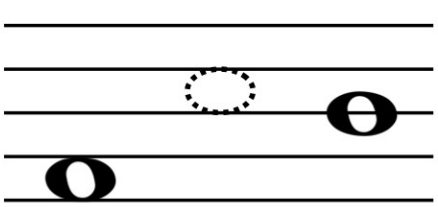

5.
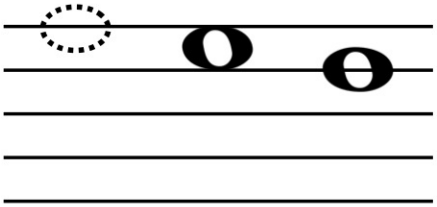

6.
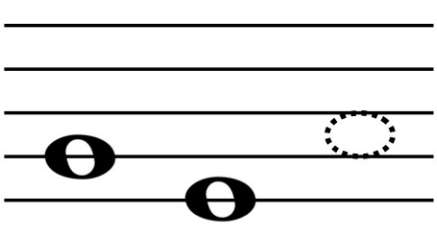

DIRECTIONS:

For #7-12, **DRAW** a note in each box on any line or space that's **HIGHER** in pitch than the other two. Try not to use the same pitched note more than twice for your answers.

7.
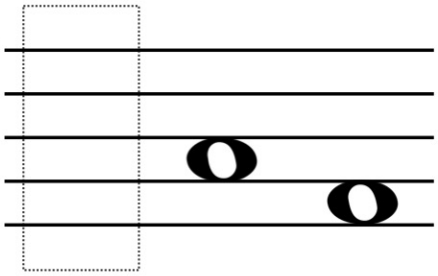

8.
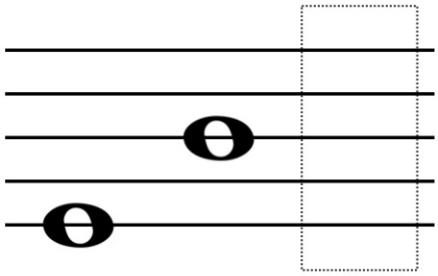

9.
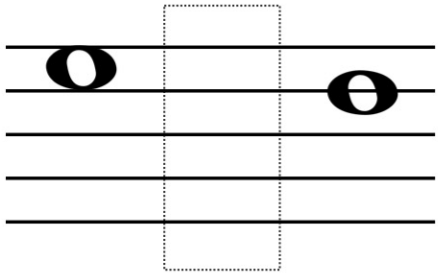

10.
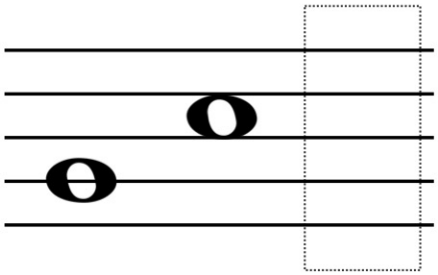

11.
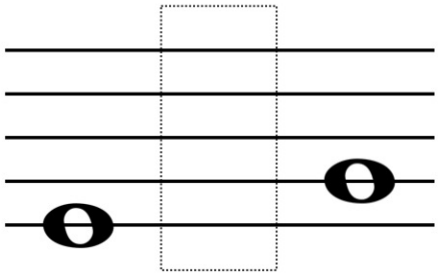

12.
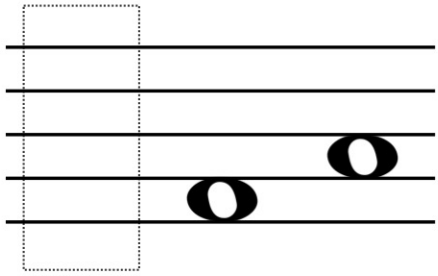

COPYRIGHT 2020 MUSIC WITH SARA BIBEE

TRACE 'N DRAW

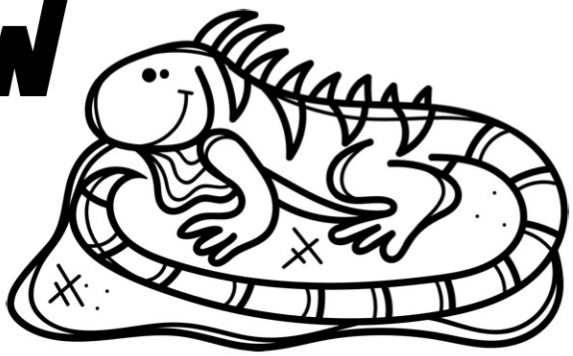

NAME: _____

DIRECTIONS:

For #1-6, **TRACE** along the dotted lines to show a note **LOWER** in pitch than the other two.

1.
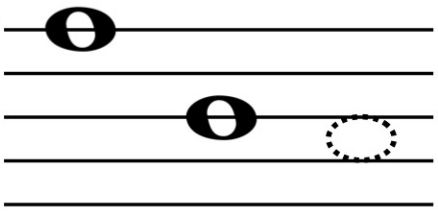

2.
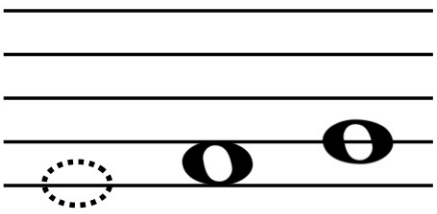

3.
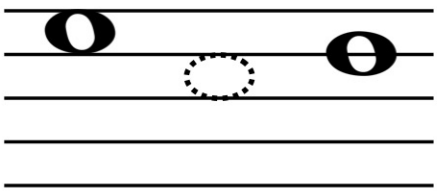

4.
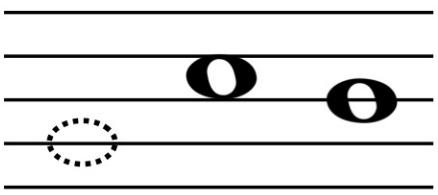

5.
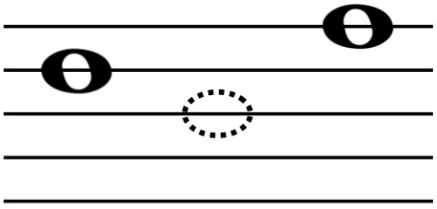

6.
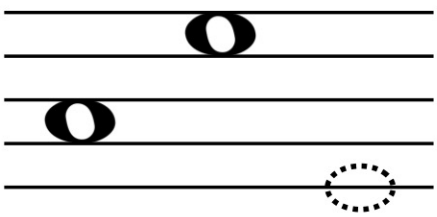

DIRECTIONS:

For #7-12, **DRAW** a note in each box on any line or space that's **LOWER** in pitch than the other two. Try not to use the same pitched note more than twice for your answers.

7.
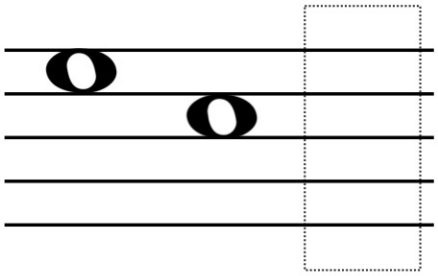

8.
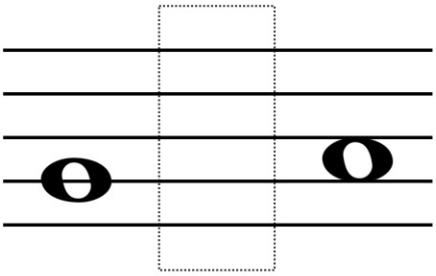

9.
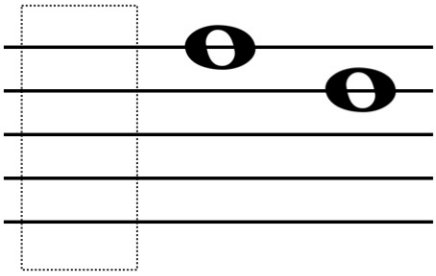

10.
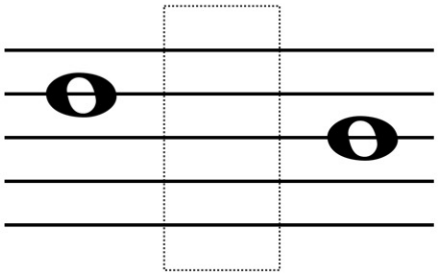

11.
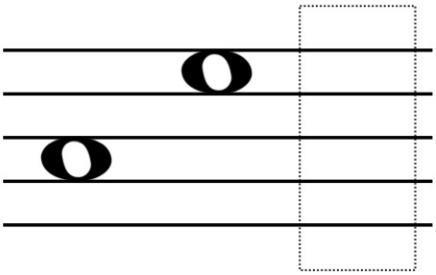

12.
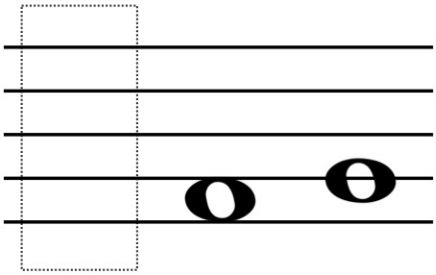

COPYRIGHT 2020 MUSIC WITH SARA BIBEE

TRACE 'N DRAW

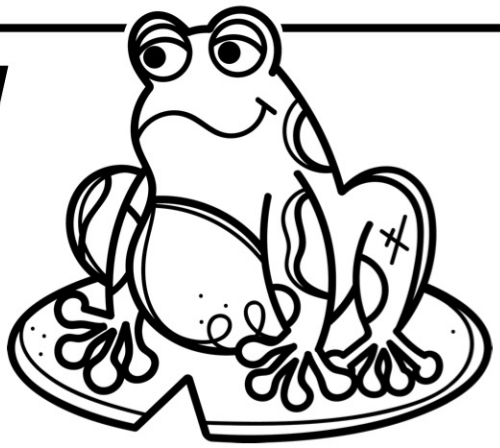

NAME: _____

DIRECTIONS:

For #1-6, **TRACE** along the dotted lines to show a note that's **BETWEEN** the pitch of the other two notes.

1.
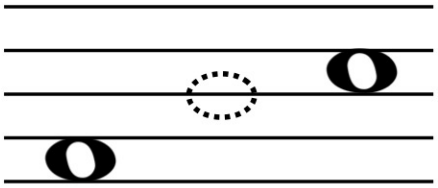

2.
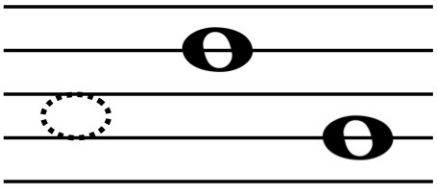

3.
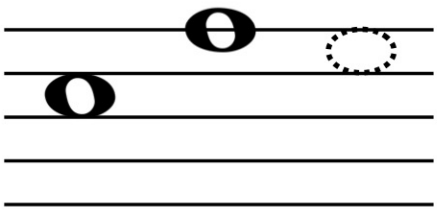

4.
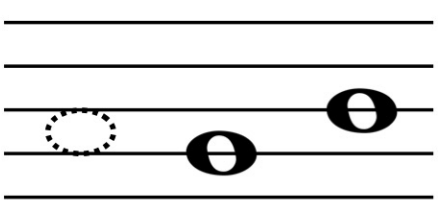

5.
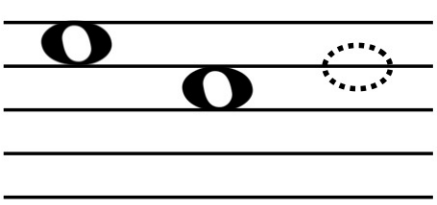

6.
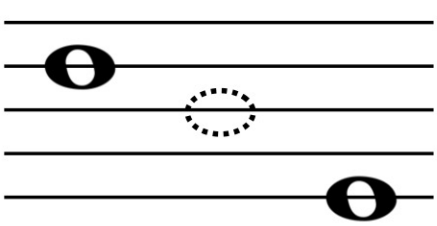

DIRECTIONS:

For #7-12, **DRAW** a note in each box on any line or space that's **BETWEEN** the pitch of the other two notes. Try not to use the same pitched note more than twice for your answers.

7.
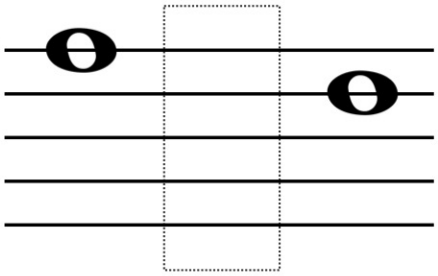

8.
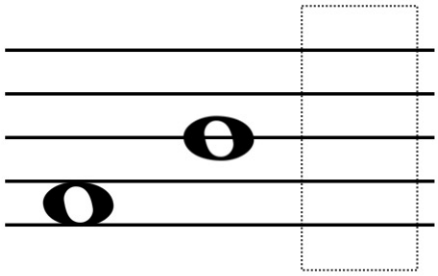

9.
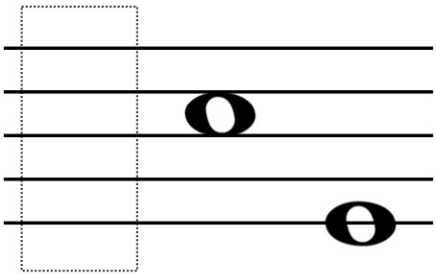

10.
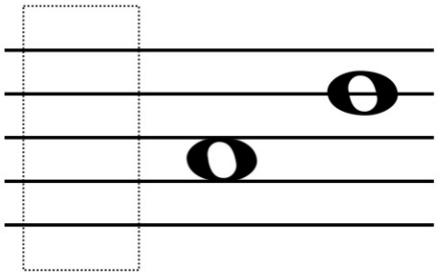

11.
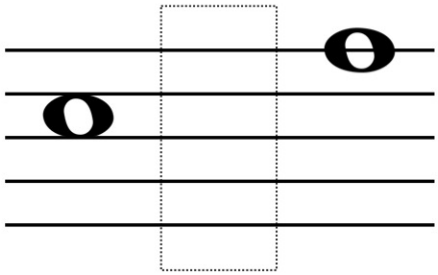

12.
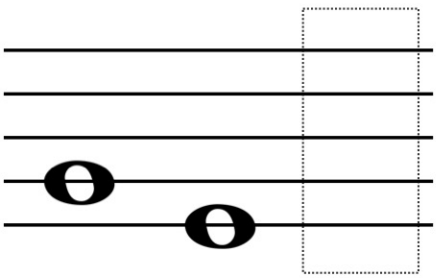

COPYRIGHT 2020 MUSIC WITH SARA BIBEE

UP AND DOWN

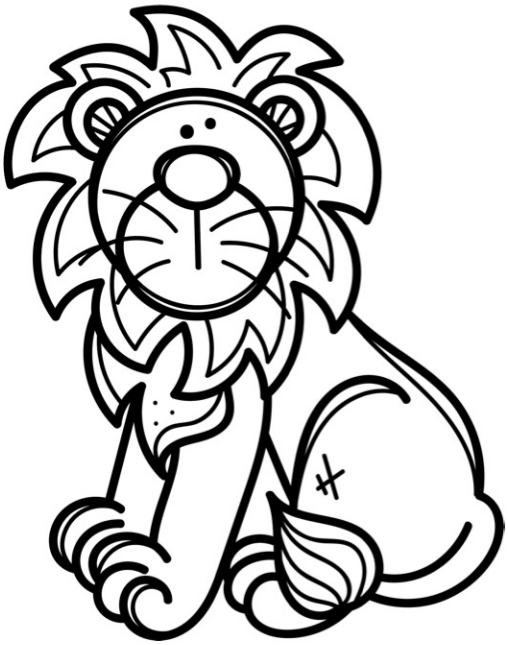

NAME: _____

DIRECTIONS:

Draw an arrow in each box to show whether the pitch is moving higher or lower between each note.

An **UPWARD** arrow ↑ shows the pitch moving **HIGHER**.

A **DOWNWARD** arrow ↓ shows the pitch moving **LOWER**.

1.

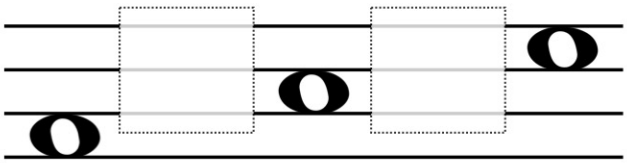

2.

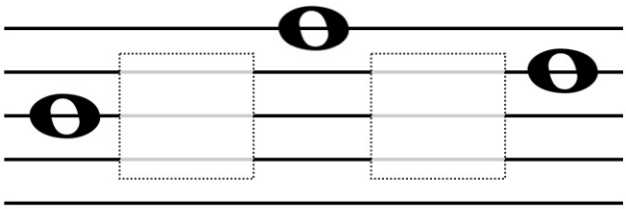

3.

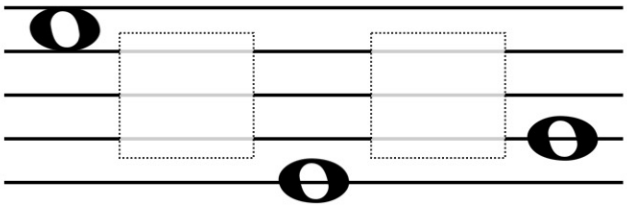

4.

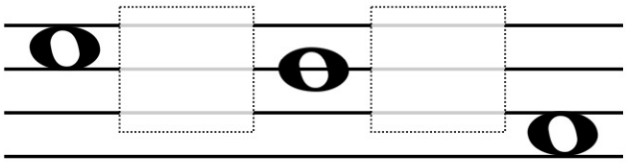

5.

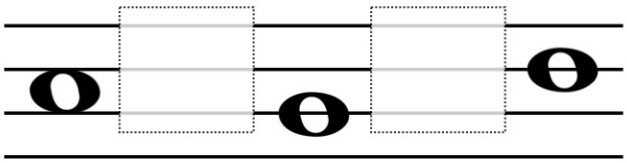

6.

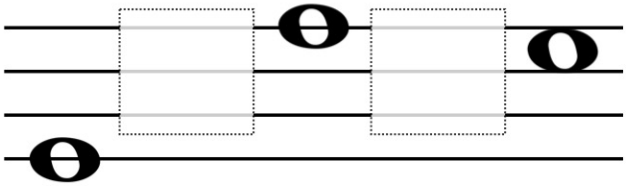

7.

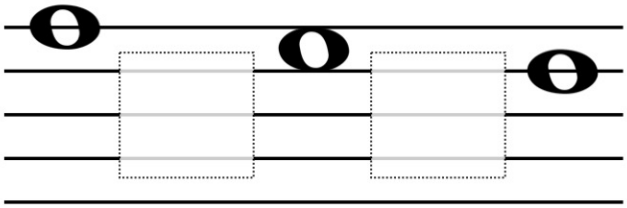

8.

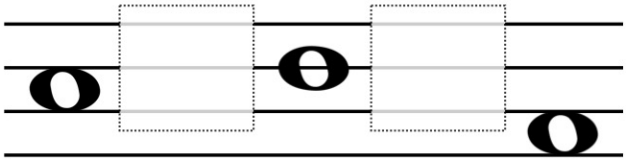

COPYRIGHT 2020 MUSIC WITH SARA BIBEE

FINDING HIGHS & LOWS

NAME: _____

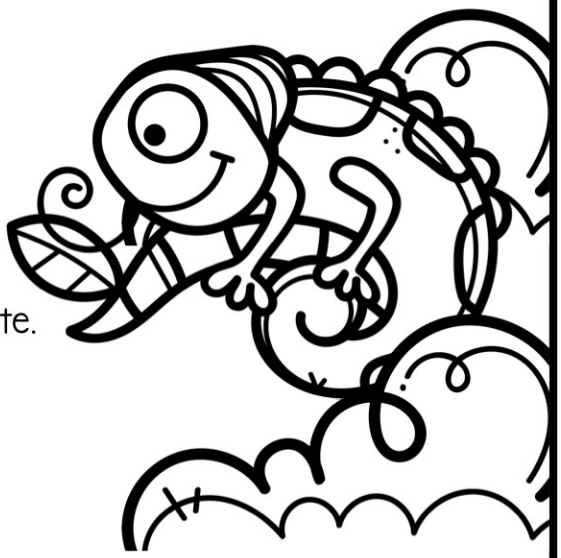

DIRECTIONS:

Complete the following for each staff below:

- △ – Draw a **TRIANGLE** around the **HIGHEST** pitched note.
- □ – Draw a **SQUARE** around the **LOWEST** pitched note.
- ○ – Draw a **CIRCLE** around the **MIDDLE** pitched notes.

***These are pitched between the highest and lowest notes.

1.

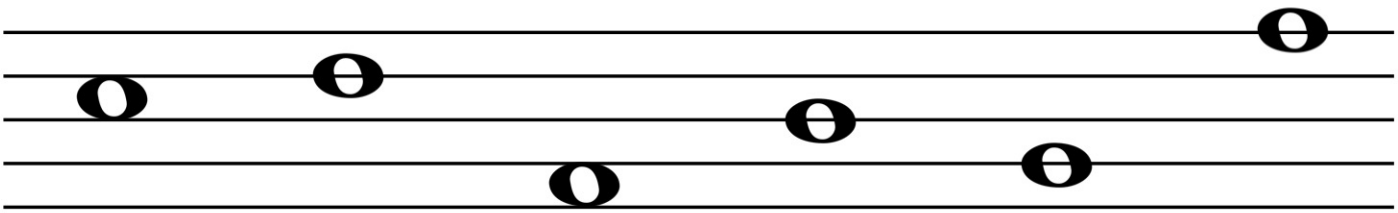

2.

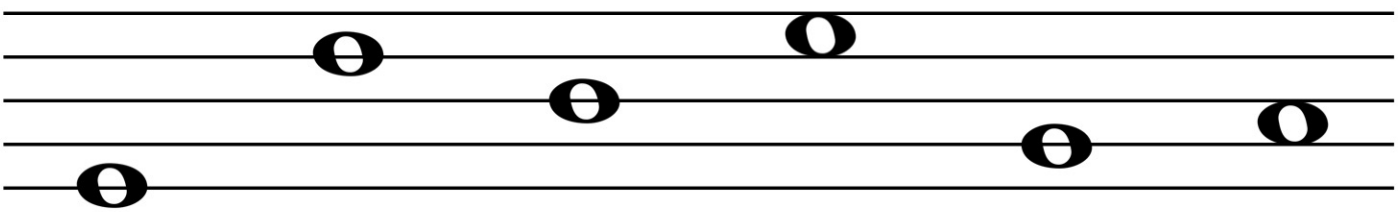

3.

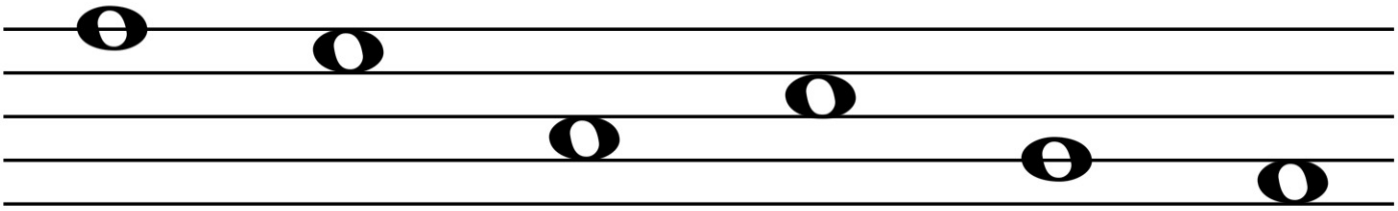

4.

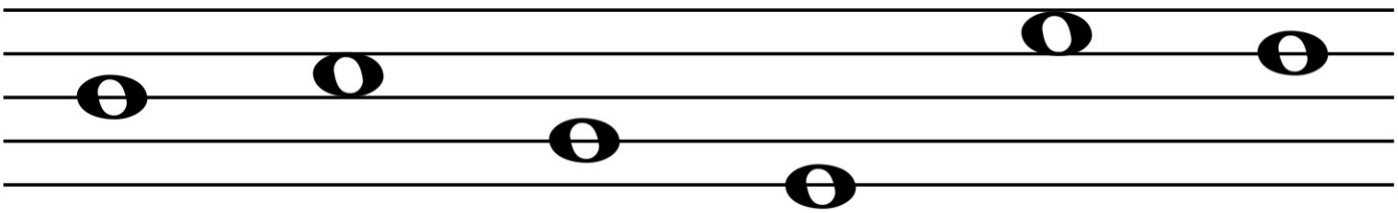

COPYRIGHT 2020 MUSIC WITH SARA BIBEE

UP AND DOWN

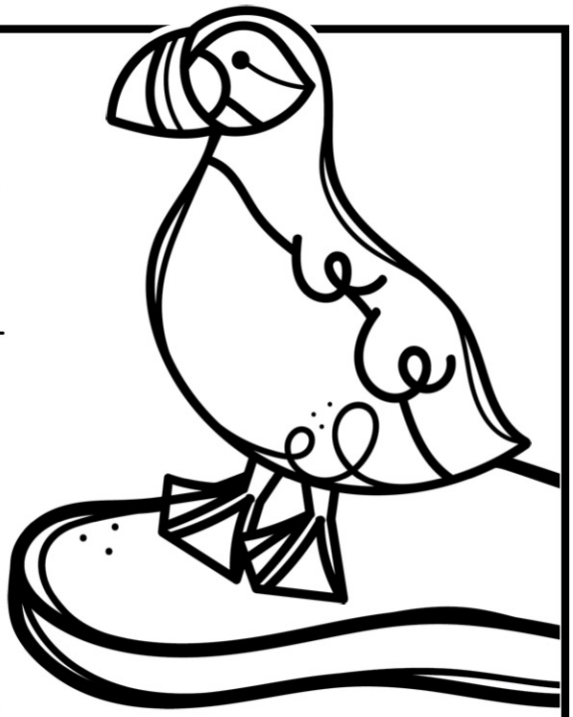

NAME: _____

DIRECTIONS:

Draw an arrow in each box to show whether the pitch is moving higher or lower between each note.

An **UPWARD** arrow ↑ shows the pitch moving **HIGHER**.

A **DOWNWARD** arrow ↓ shows the pitch moving **LOWER**.

1.

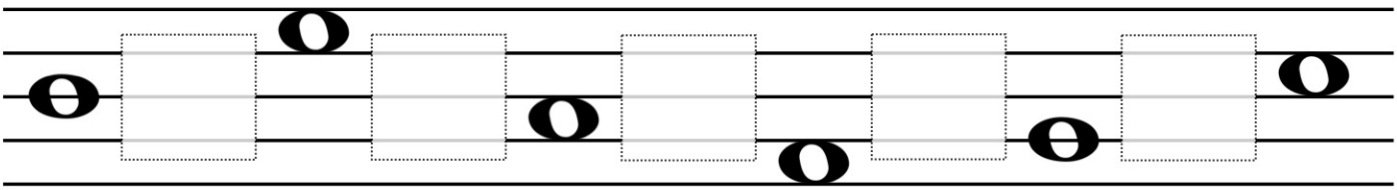

2.

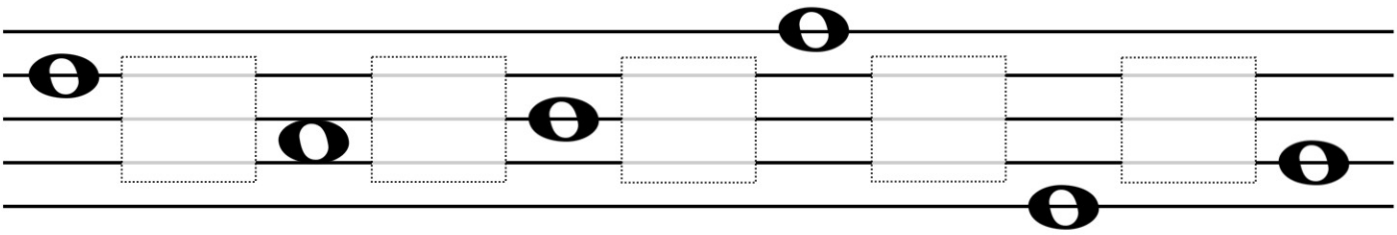

3.

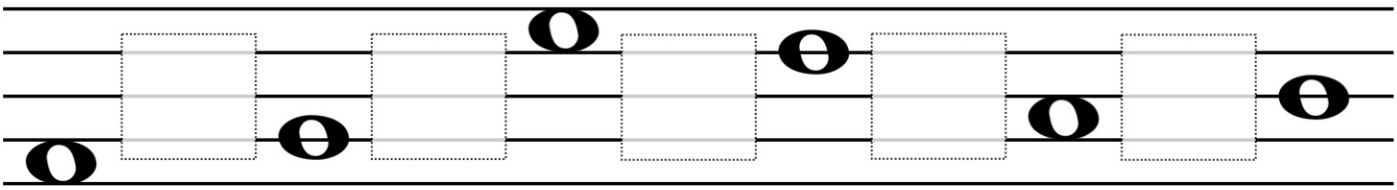

4.

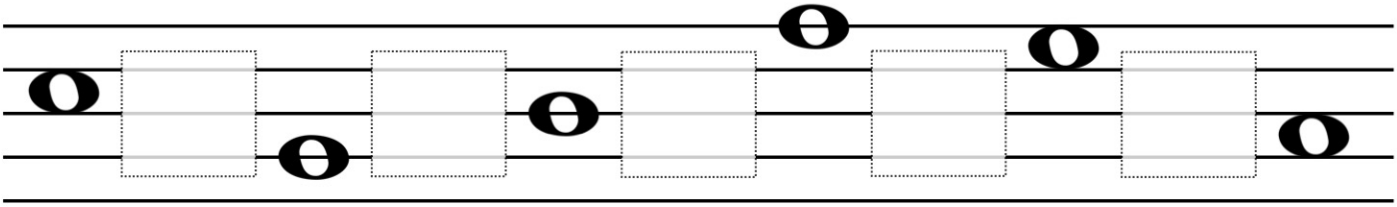

COPYRIGHT 2020 MUSIC WITH SARA BIBEE

DOTTED LINES

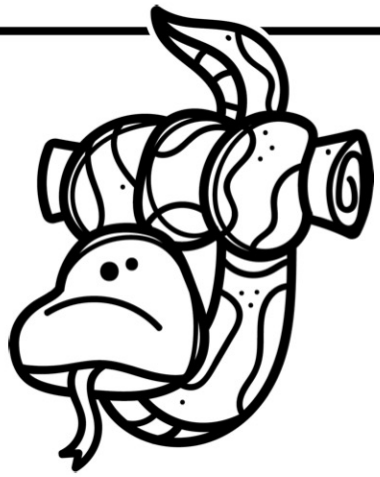

NAME: _____

DIRECTIONS:

Trace along the dotted lines to show notes that follow the pitch direction of the arrows.

1.

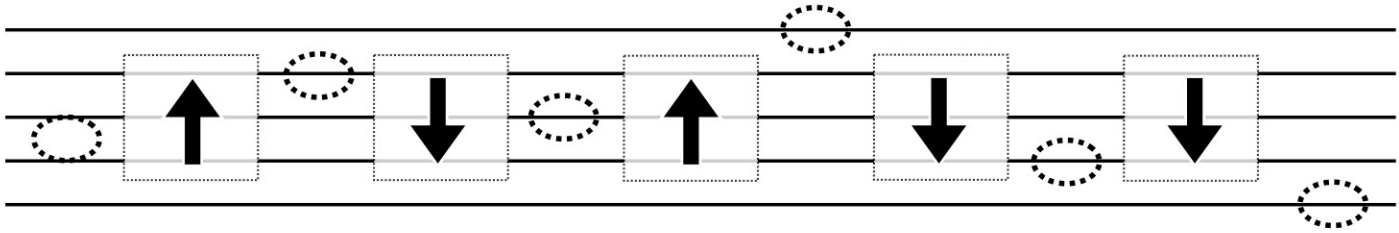

2.

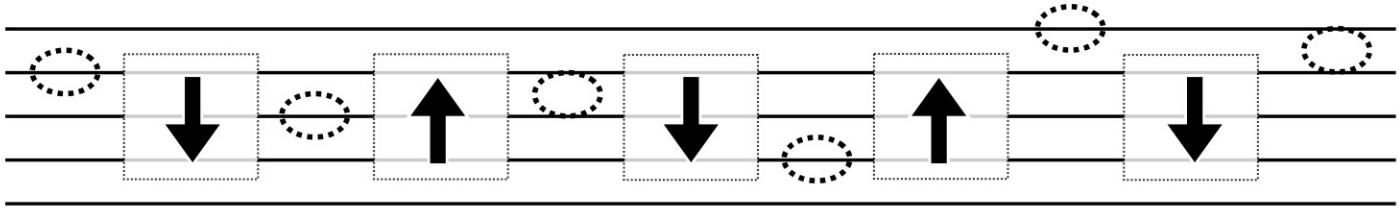

3.

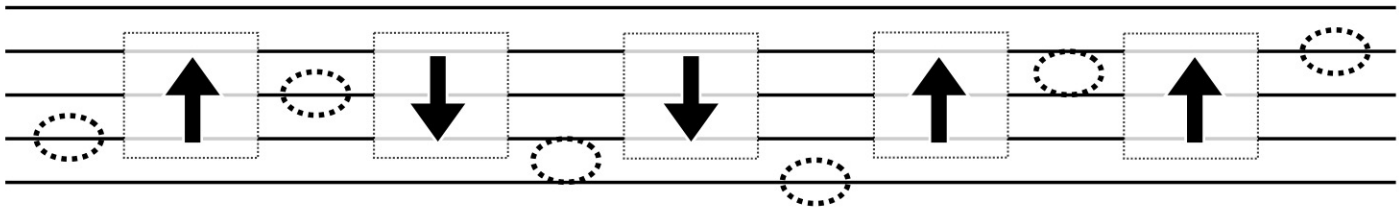

4.

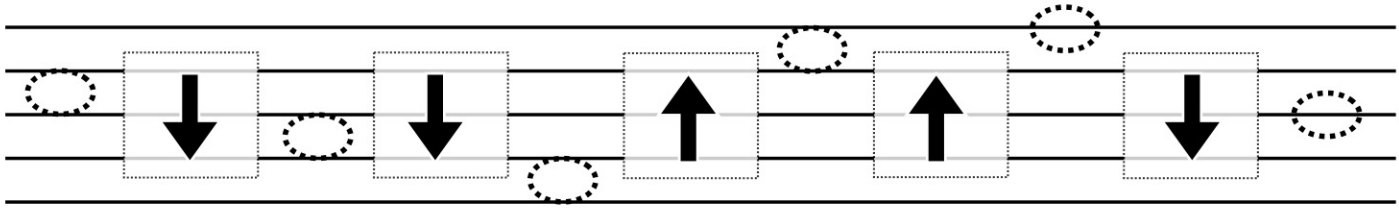

COPYRIGHT 2020 MUSIC WITH SARA BIBEE

DRAWING NOTES

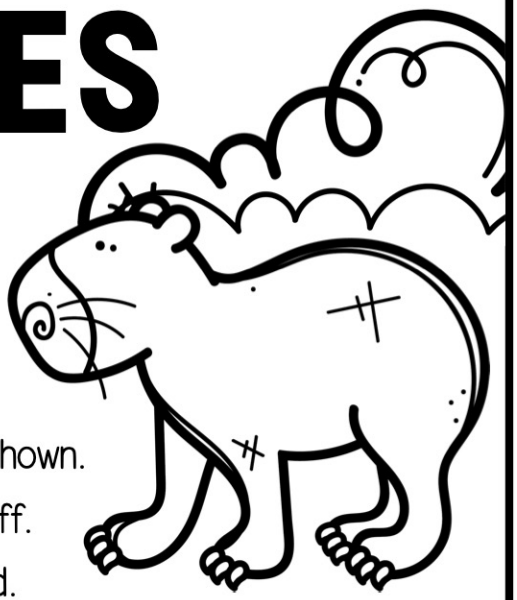

NAME: _____

DIRECTIONS:

- Draw notes in between the arrows that reflect the direction shown.
- Try not to use the same pitched note more than once per staff.
- Starting and ending pitches for each staff have been provided.

1.

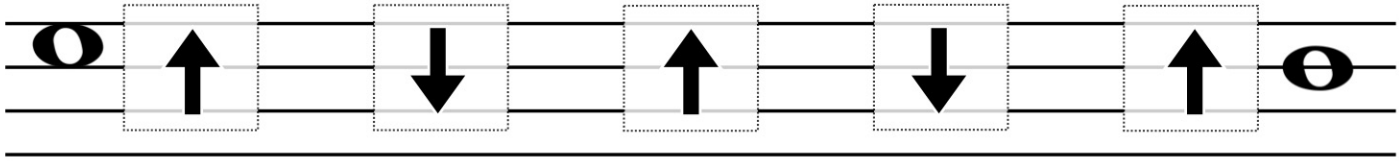

2.

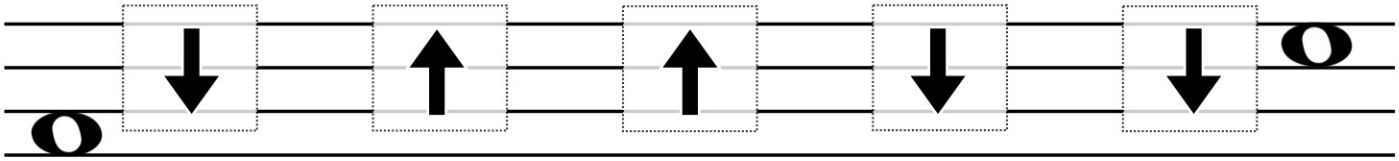

3.

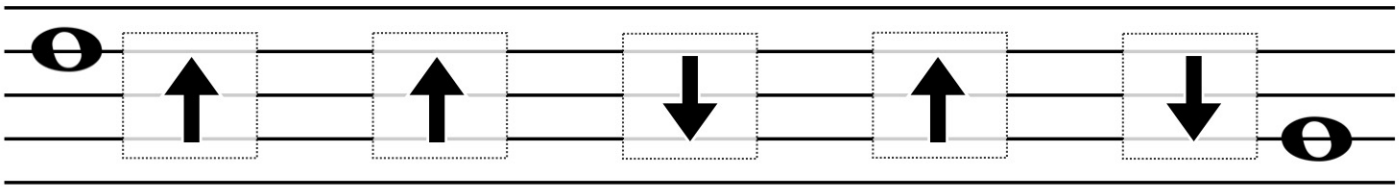

4.

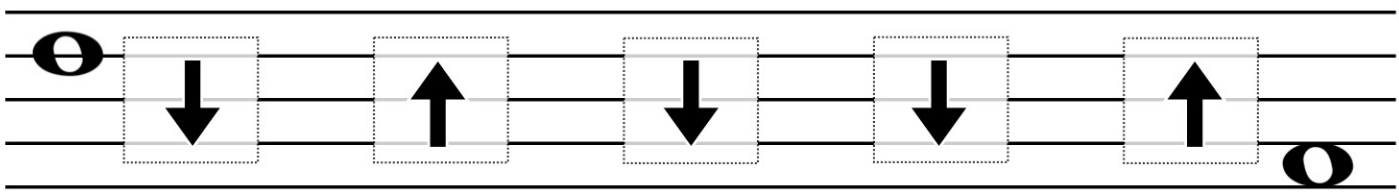

COPYRIGHT 2020 MUSIC WITH SARA BIBEE

POINT 'N DRAW

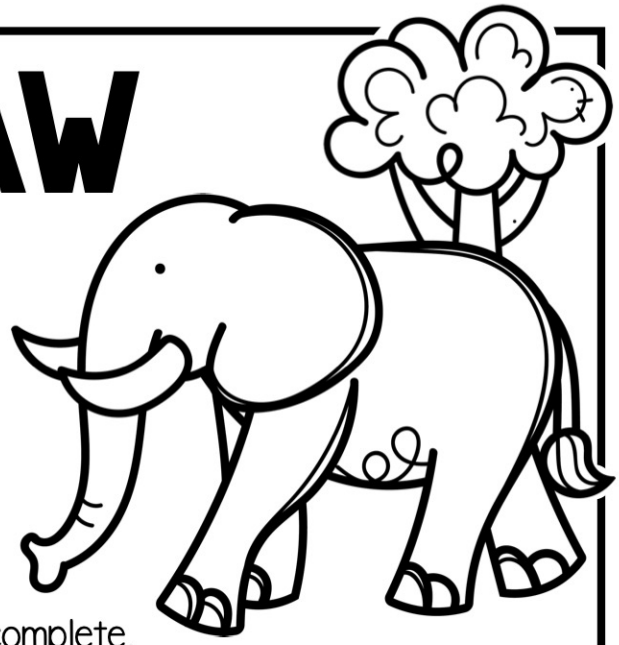

NAME: _____

DIRECTIONS:

- Add notes and arrows on each staff to create a correct display of pitches moving up and down.
- Each staff should have **6 NOTES**, and **5 ARROWS** when complete.
- Some notes and arrows have been provided, try not to use the same pitched note more than once per staff.

1.

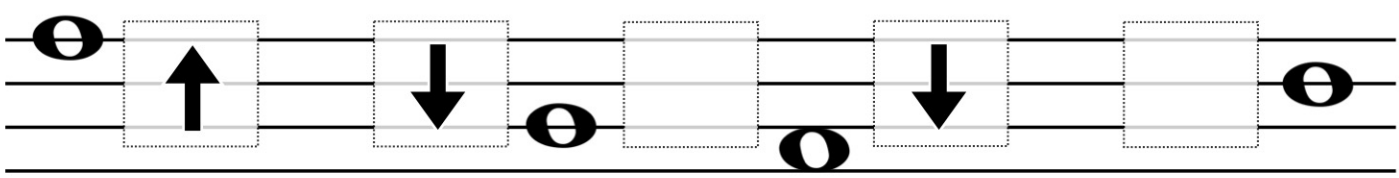

2.

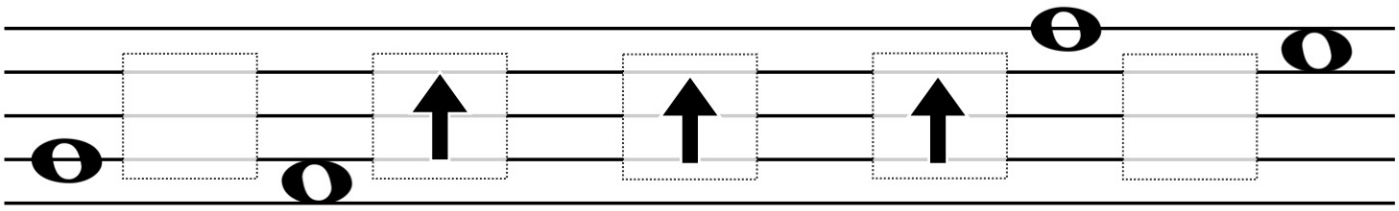

3.

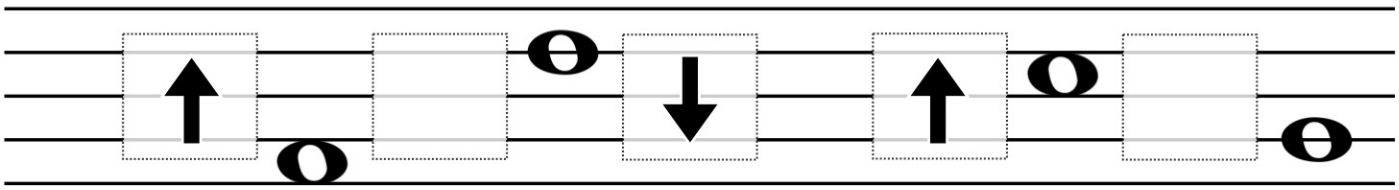

4.

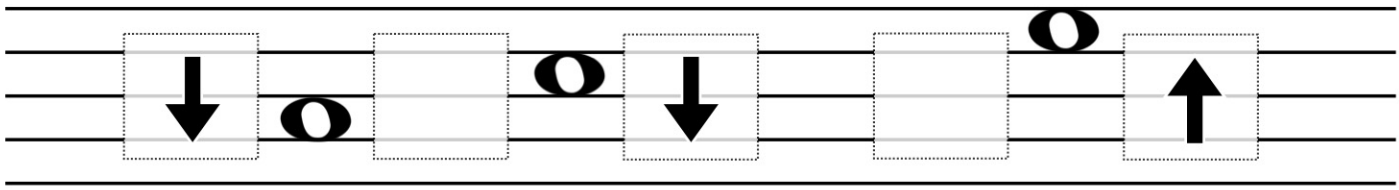

COPYRIGHT 2020 MUSIC WITH SARA BIBEE

FREE POINT 'N DRAW

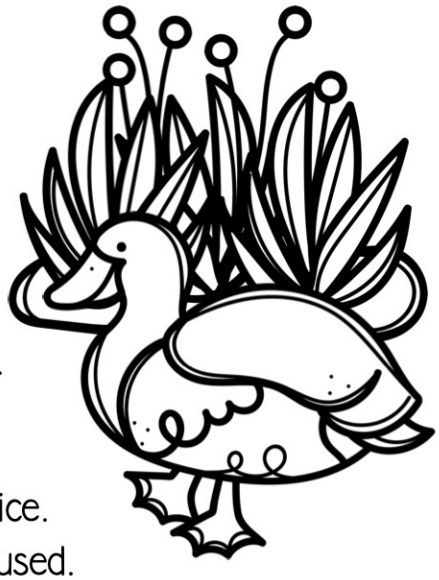

NAME: _____

DIRECTIONS:

- Be creative! Add notes and arrows on each staff to create a correct display of pitches moving up and down.
- Each staff should have **6 NOTES**, and **5 ARROWS** when complete.
- The first few notes and arrows have been provided.
- **PER STAFF:** Try not to use the same pitched note more than twice. At least two 'up' and two 'down' arrows should be used.

1.

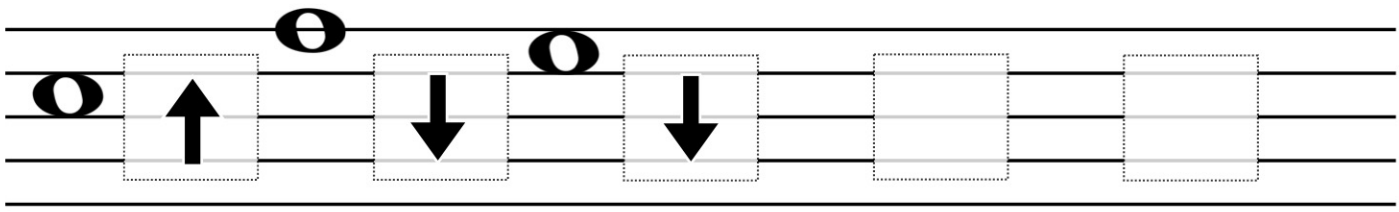

2.

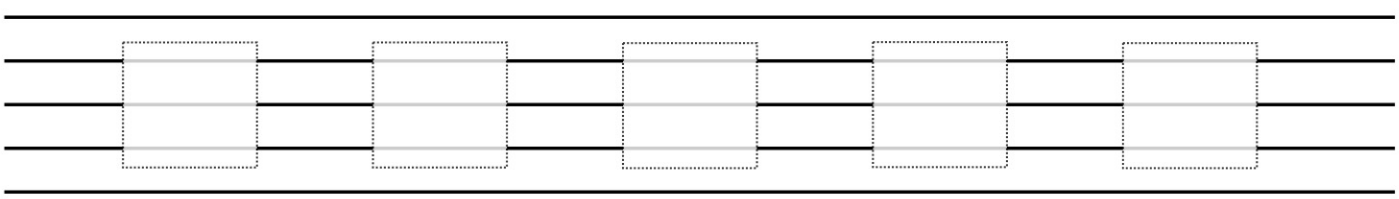

3.

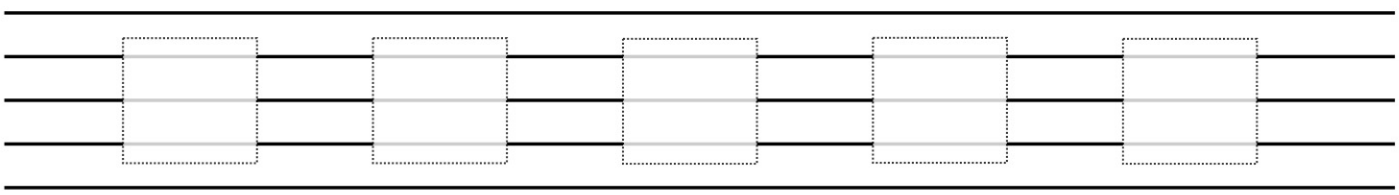

4.

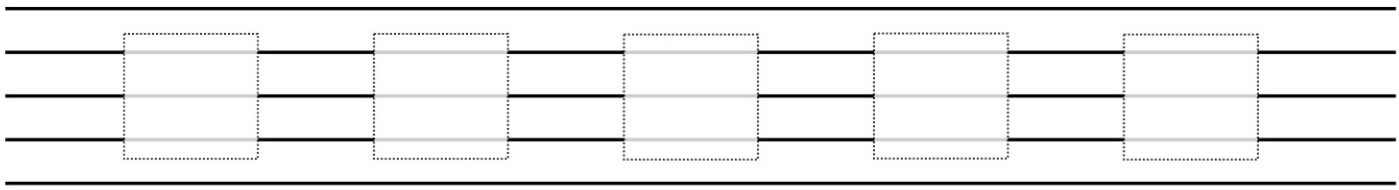

COPYRIGHT 2020 MUSIC WITH SARA BIBEE

IF YOU LIKED THIS RESOURCE, *you may also like:*

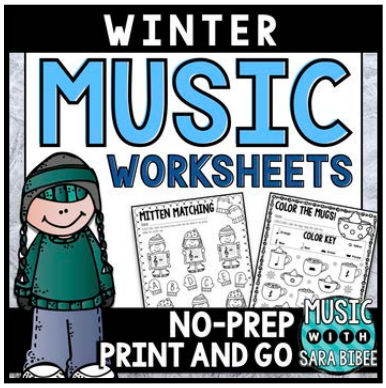

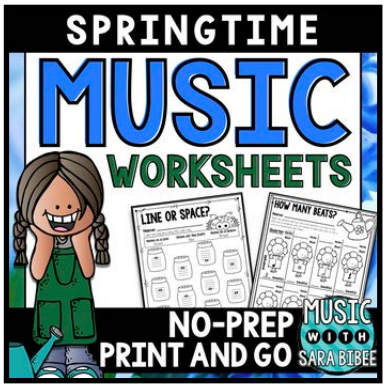

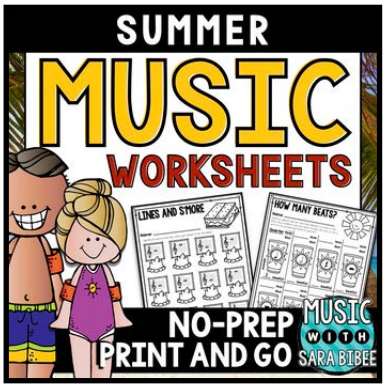

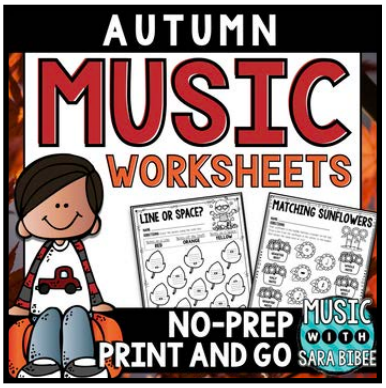

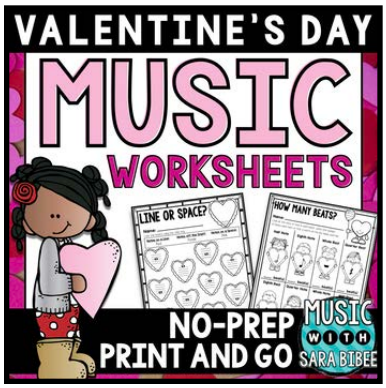

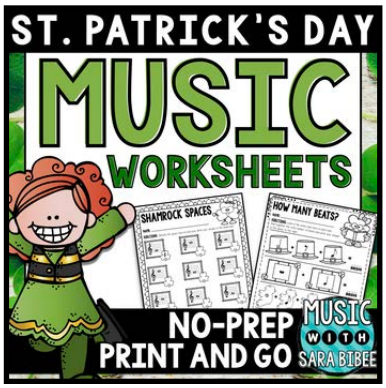

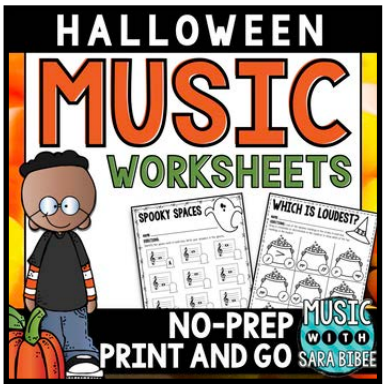

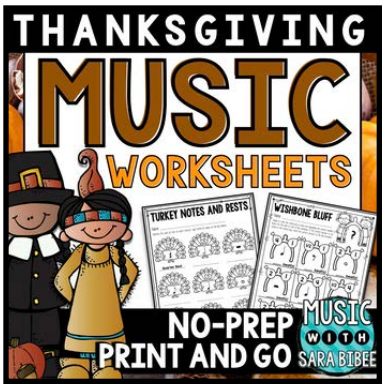

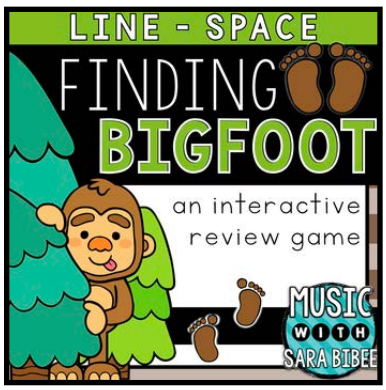

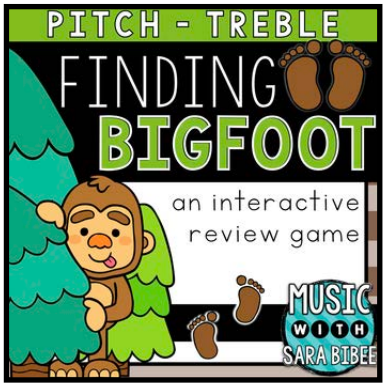

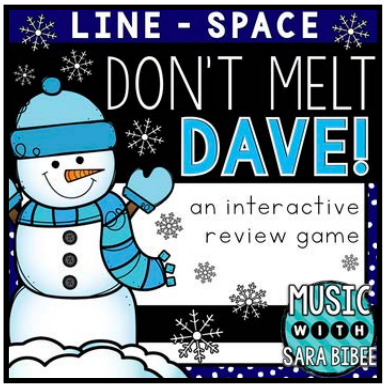

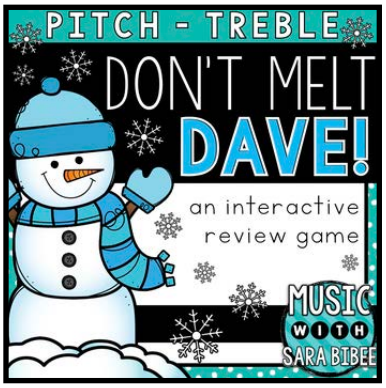

OR, YOU CAN CHECK OUT MY other categories!

click here for
FREEBIES!

click here for
NO PREP WORKSHEETS

click here for
COLORING ACTIVITIES

click here for
GAMES & FUN STUFF

click here for
RECORDER RESOURCES

click here for
DÉCOR & PRINTABLES

click here for
COMPOSER STUDY

Follow Me!

Follow me on TpT and Facebook for the latest news, freebies, and more!
Click the icons below.

thanks!

MUSIC WITH SARA BIBEE

Copyright Info

This product was made by Sara Bibee. If you have not obtained this product by purchasing through Teachers Pay Teachers, or from Sara Bibee herself, you may be in violation of copyright. If you are not the original purchaser, please go to my TpT store to purchase the item. You may click my store icon below to be directed to my site.

This product is to be used for personal and educational uses only. You may not distribute this file to other persons (students, parents, district websites, etc.) in printed or electronic form unless being used solely in the classroom/educational/license purchaser's space. PLEASE! DO NOT store my files in public storage sites. If you have further questions about copyright, please email me at: MusicWithSaraBibee@gmail.com.

thanks!

MUSIC WITH SARA BIBEE

Feedback helps!

If you have a moment, please leave feedback on freebies and paid downloads! You can earn credits toward future TpT purchases, and quality feedback helps both sellers and educators alike!

You can leave feedback by going to the "My Purchases" section of your TpT account, or by visiting specific product pages.

thank you!

CREDITS

Thank you to the following artists for the amazing fonts and clipart:

Creating 4 the CLASSROOM
Mrs. Castellanos

DJB Fonts

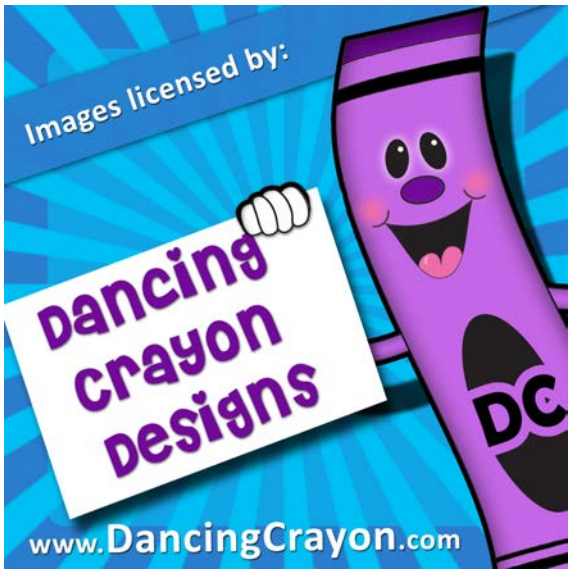

kimberly geswein fonts
Kg